Bond

Mirror, mirror, on the wall

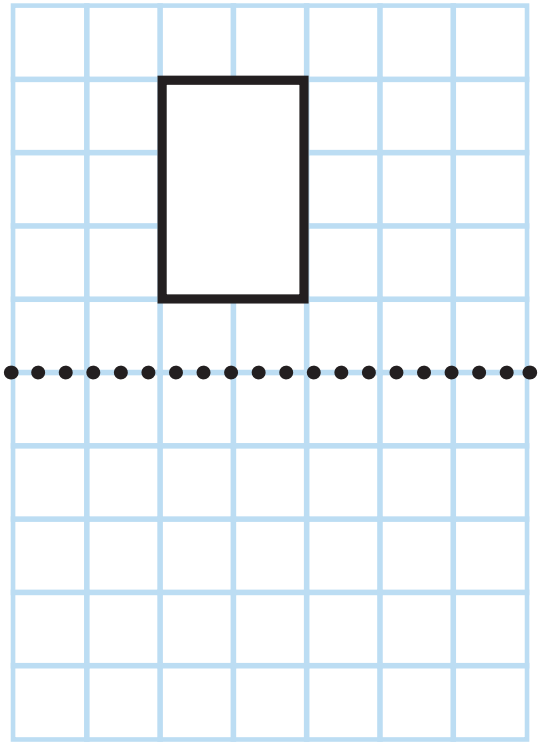

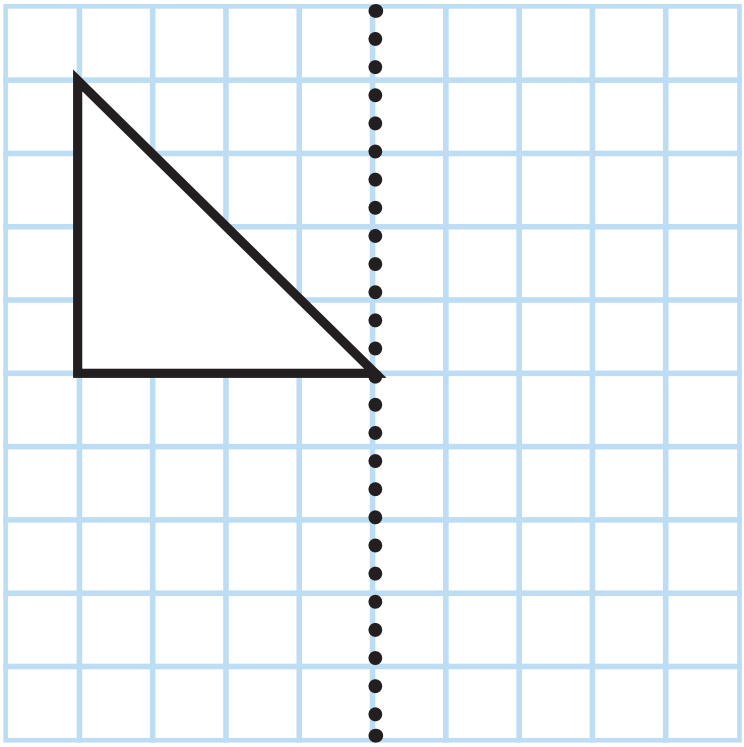

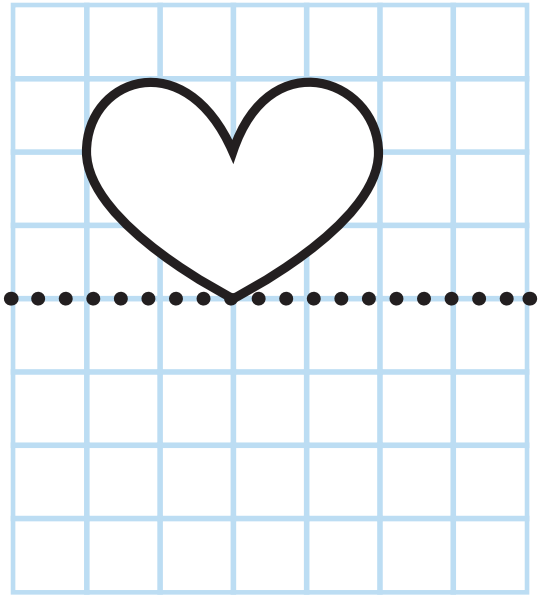

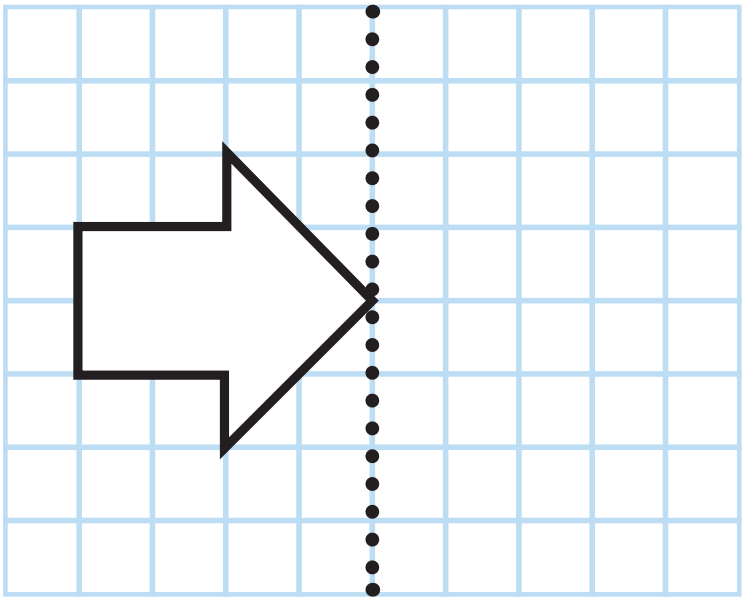

Here are some shapes with a dotted mirror line. Draw the reflection that you would expect to see.

Puzzle Pointer Use the grid to help you by counting the squares.

Taken from *Bond Brain Training for Kids: Logic Puzzles*
© Oxford University Press 2019

Answers

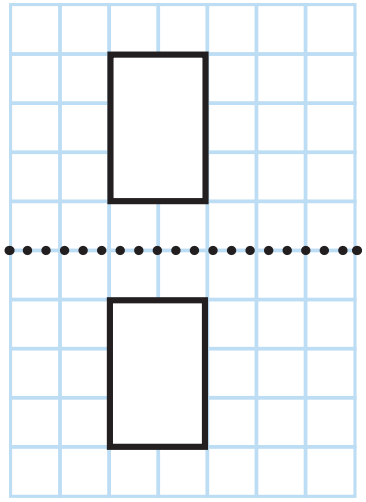

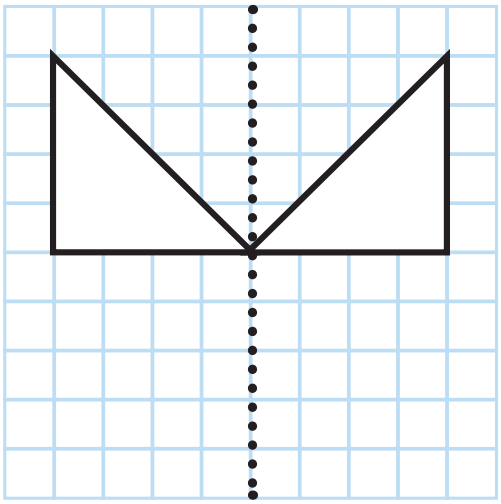

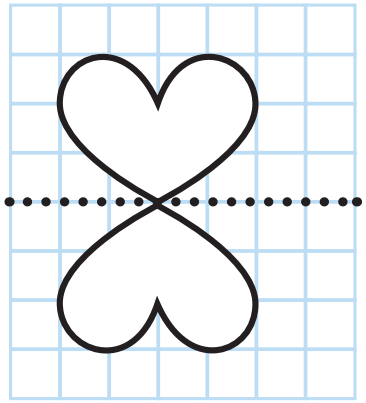

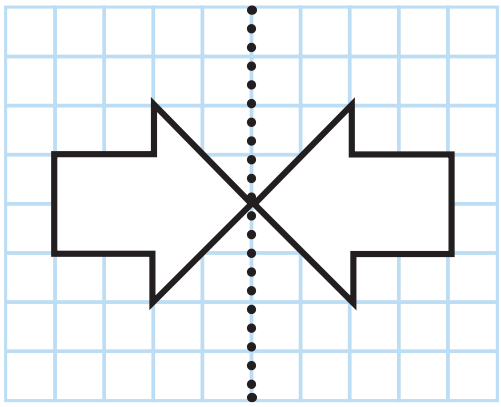

Taken from *Bond Brain Training for Kids: Logic Puzzles*
© Oxford University Press 2019